Kent Fire & Rescue Service | together

Fire Safety I Spy

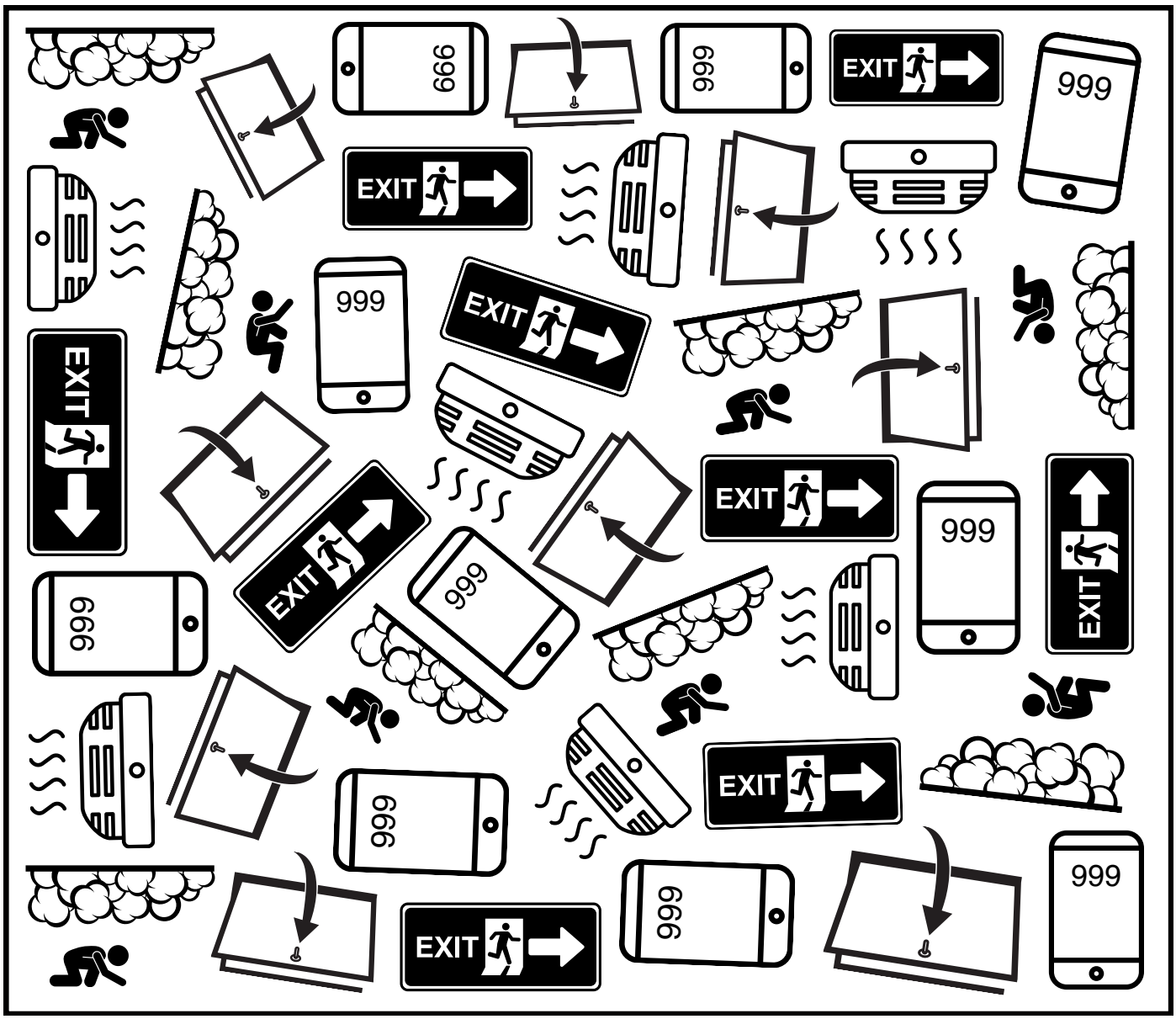

Identify the symbols from the clues below –
How **many** of each symbol are there?

Call this number in an emergency! ☐

Keep these shut at night! ☐

You should test these weekly ☐

Stay low to avoid the smoke! ☐

Practice your escape plan ☐

Kent Fire & Rescue Service | together

Fire Safety I Spy

Multiplication Madness

Now that you have counted all the symbols, complete the multiplication sums below!

1. 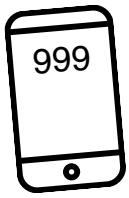

X 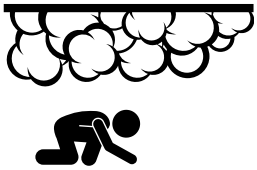 = _____

2. 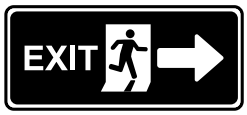

X 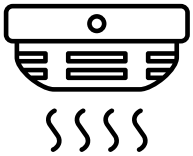 = _____

3. 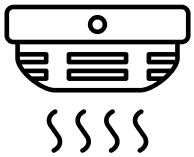
X 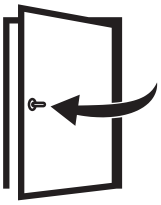 = _____

4. 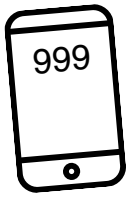

X 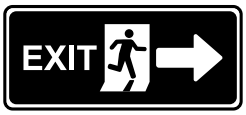

= _____

5. 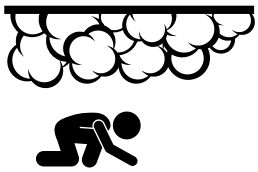
X 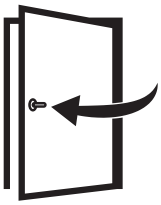 = _____

Kent Fire & Rescue Service | together

Answers

Fire Safety I Spy

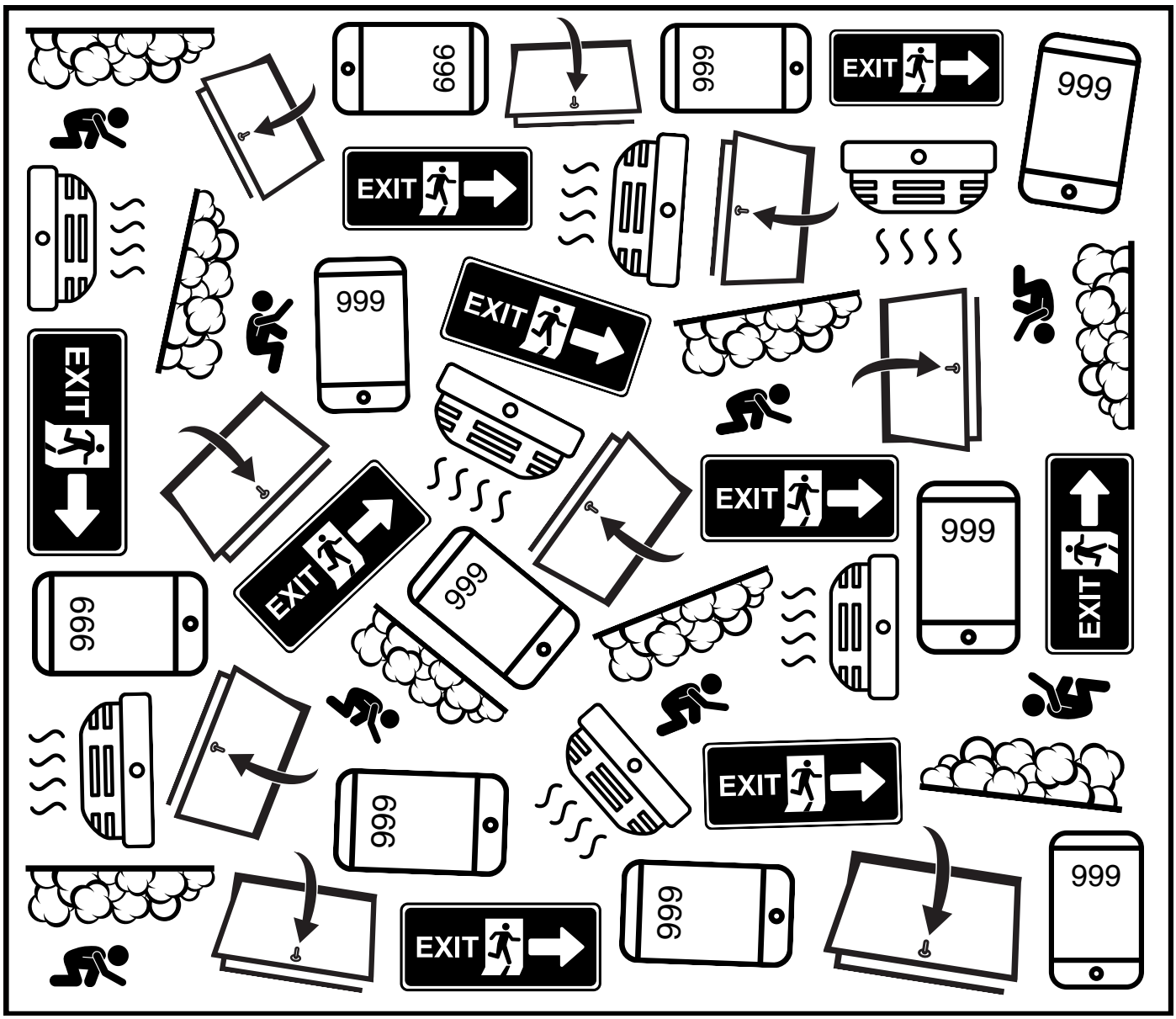

Identify the symbols from the clues below –
How **many** of each symbol are there?

Call this number in an emergency!	10	Keep these shut at night!	9	You should test these weekly	7
Stay low to avoid the smoke!	8	Practice your escape plan	9		

Kent Fire & Rescue Service | together

Answers

Fire Safety I Spy

Multiplication Madness

Now that you have counted all the symbols, complete the multiplication sums below!

1. 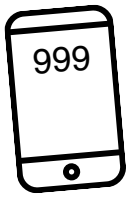

X 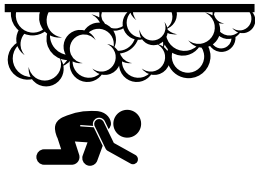 = **80**

2. 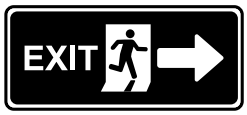

X 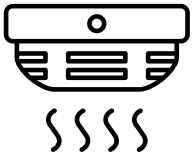 = **63**

3. 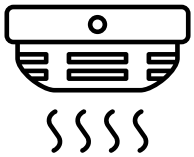 X 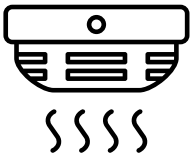 = **49**

4. 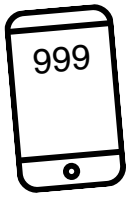

X 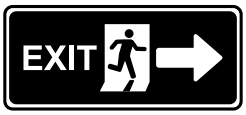

= **90**

5. 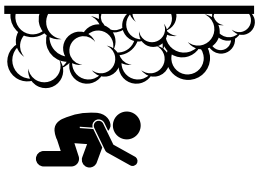 X 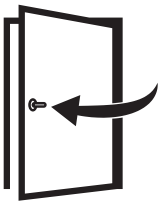 = **72**